くみ	ばん	なまえ

❼ 10より おおきい かずを かぞえよう

1 いくつ あるでしょうか。

①

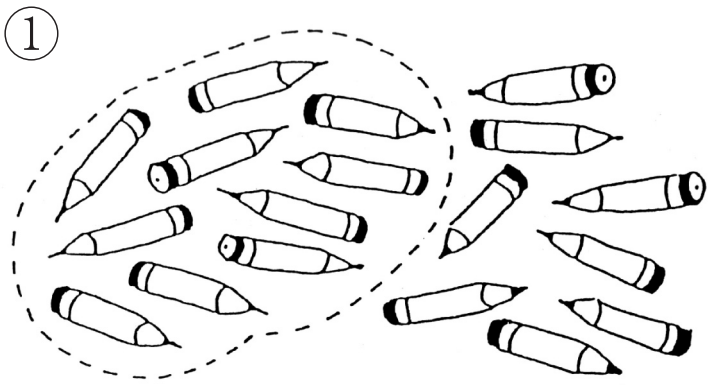

10ぽんと □ぽんで □ぽん

まとまりの かず　ばらの かず

②

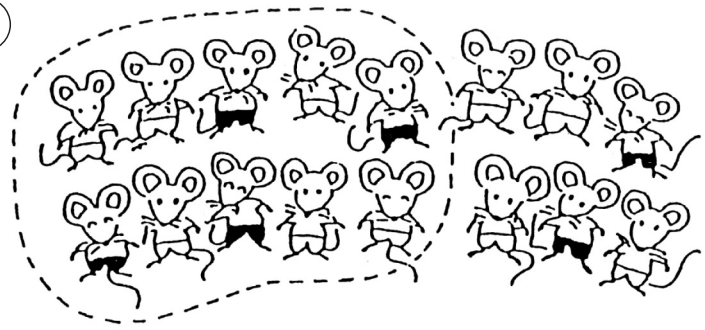

□ぴきと □ぴきで □ぴき

③

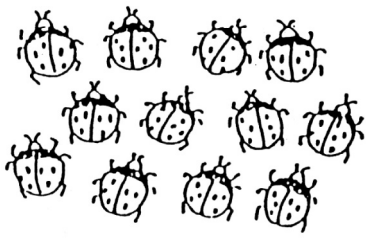

□ひき

④

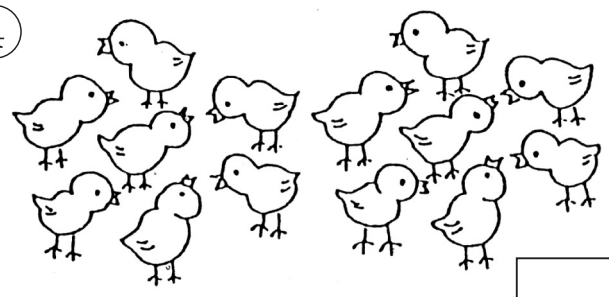

□わ

⑤

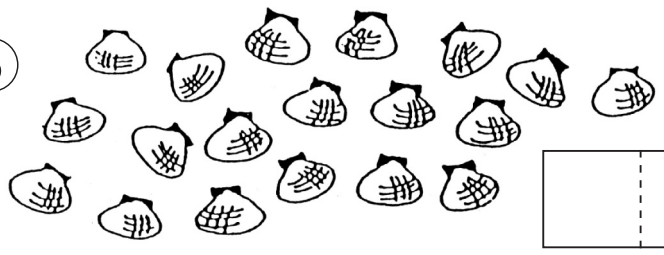

□こ

⑥

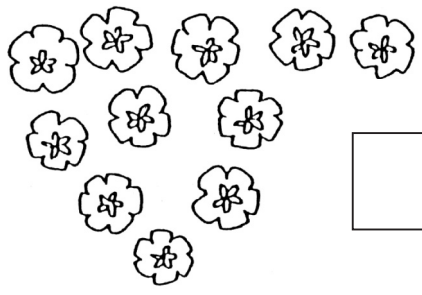

□こ

2

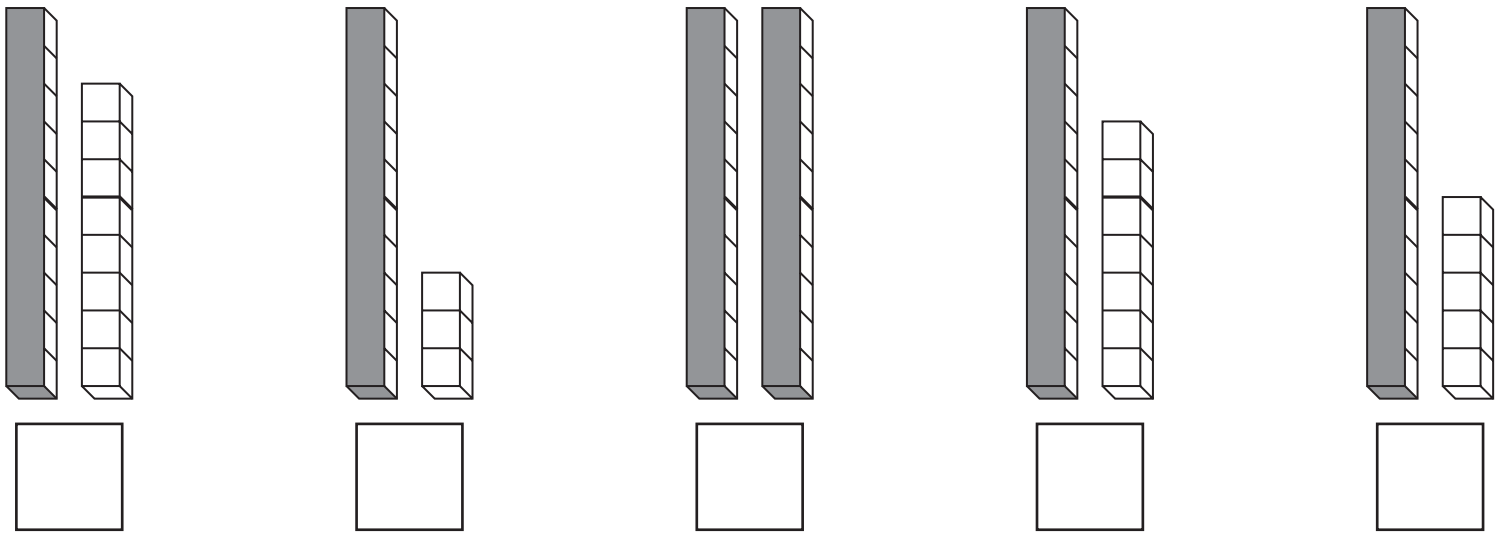

ぶろっくは いくつ ありますか。

（1はこと
ばら 8こ）

ひとつだけ ぬりましょう。

やさしかった　ふつう　むずかしかった